GS 1. — 1. kolokvij (B) (2023./2024.)

Zadatak 1.

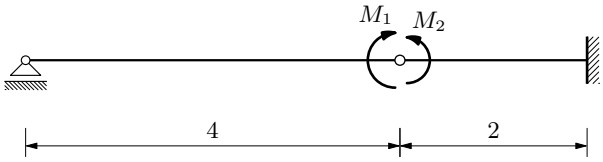

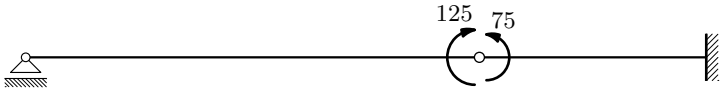

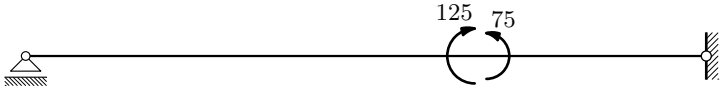

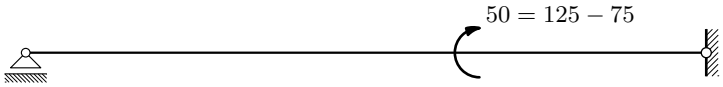

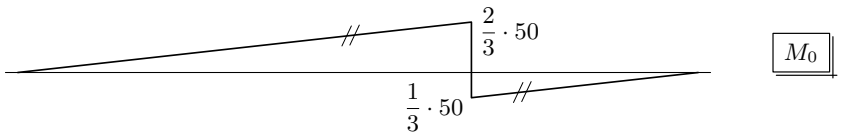

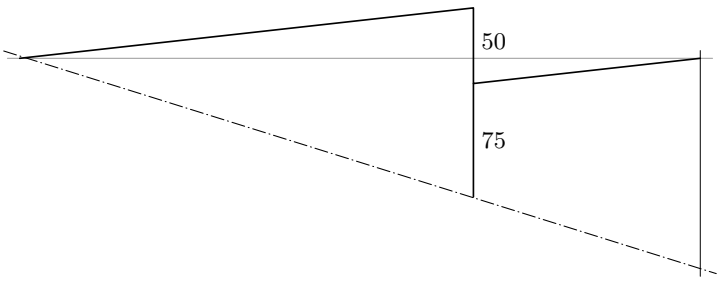

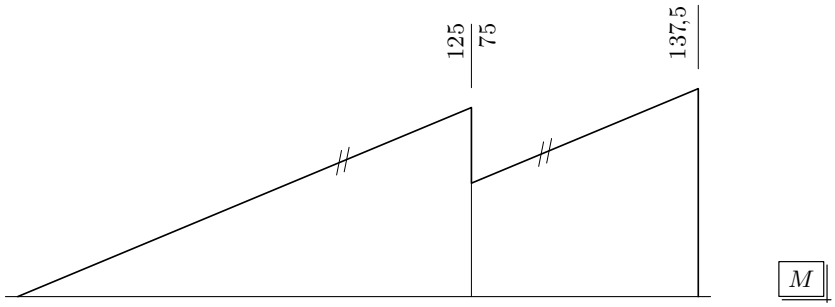

Superpozicijskim postupkom nacrtajte dijagram momenata savijanja!

$M_1 = 125\,\text{kNm}$

$M_2 = 75\,\text{kNm}$